Name: Date:

XMAS MATH

Count to ten with this fun Christmas counting exercise.

3 + 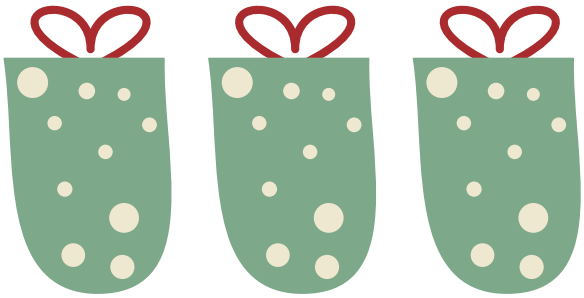

2 + 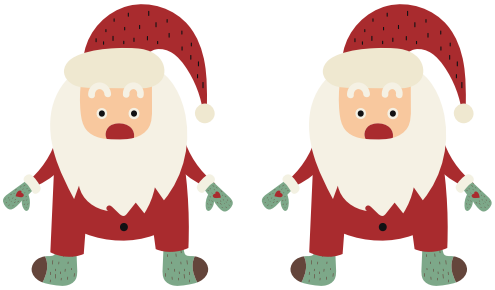

1 + 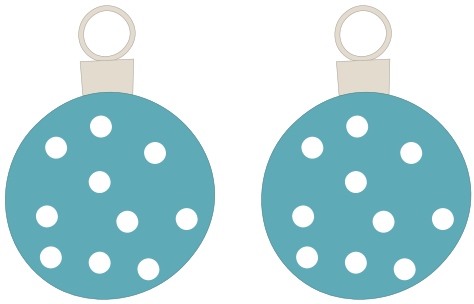

4 + 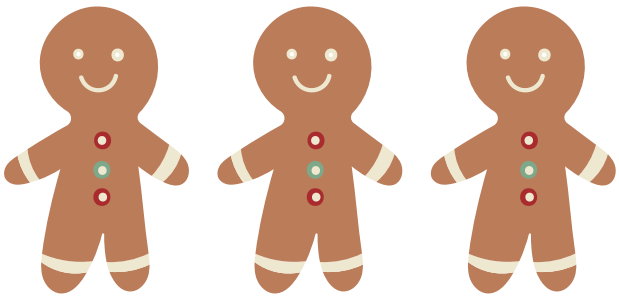

5+ 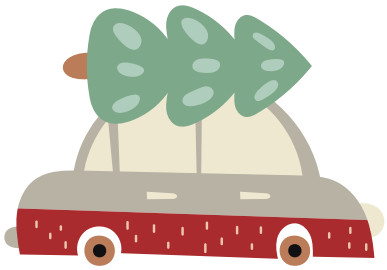

3+ 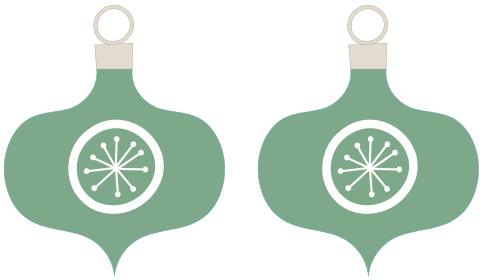

1+ 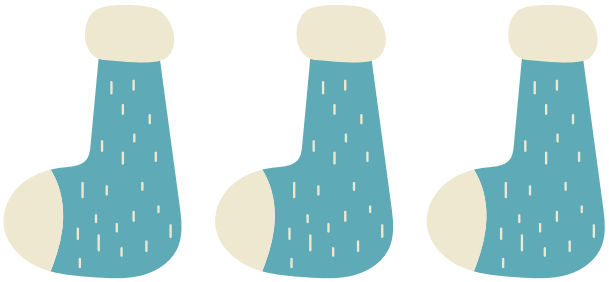

7+ 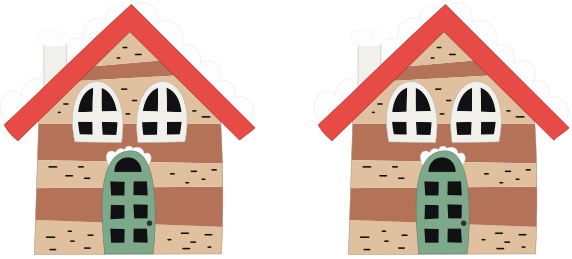

6+ 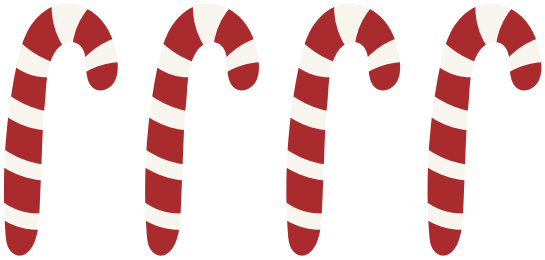

2+ 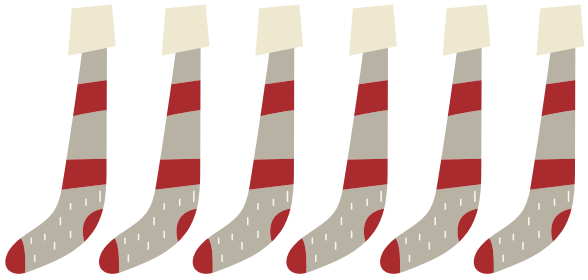

4+ 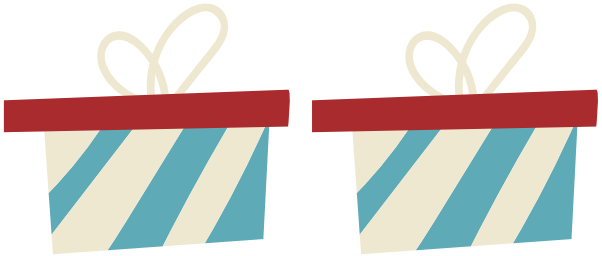

8+ 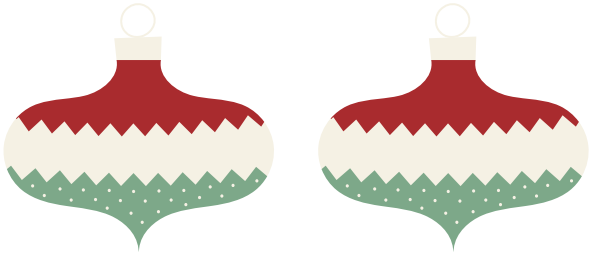

6+ 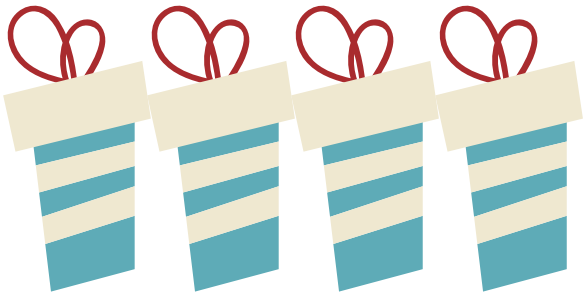

5+ 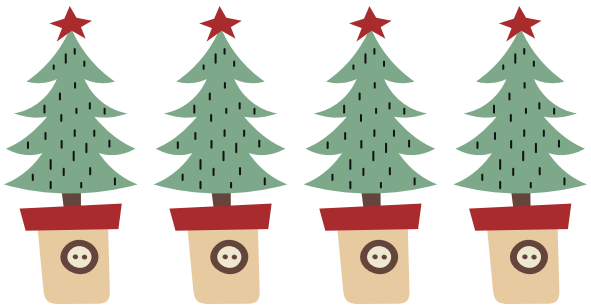

Name:_____

Christmas Subtraction!

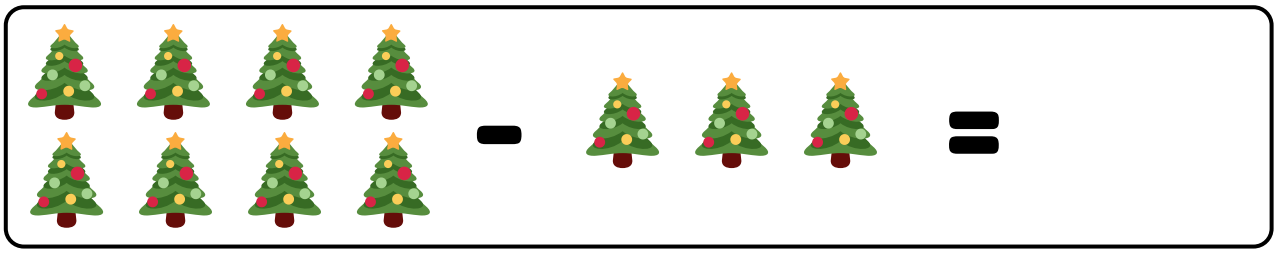

Find the difference in each equation. Write your answer after the equal sign.

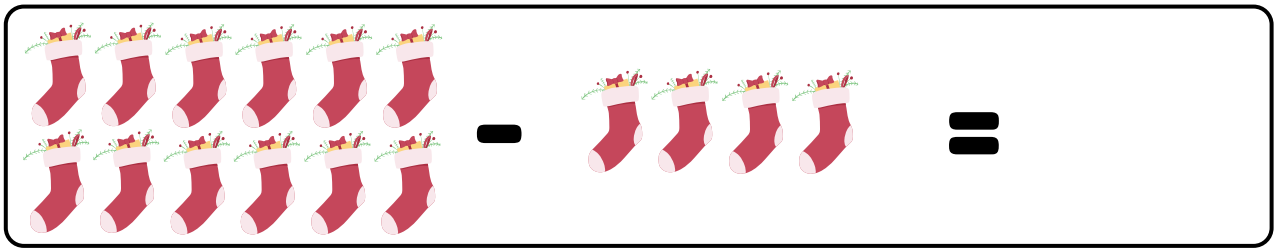

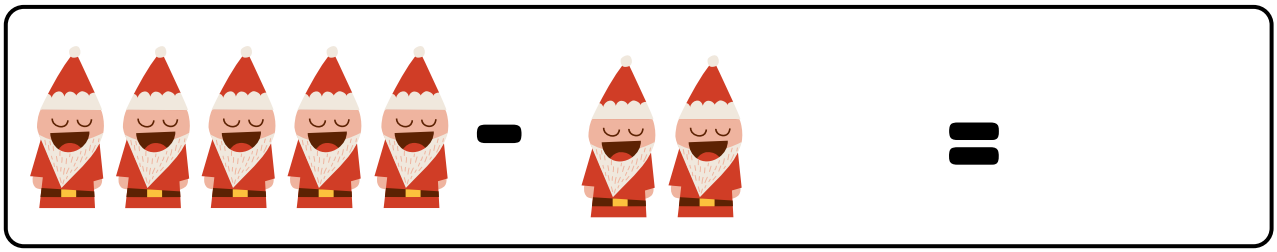

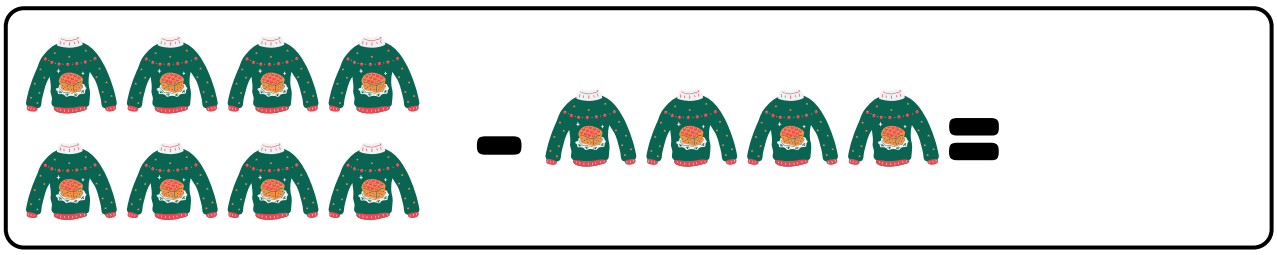

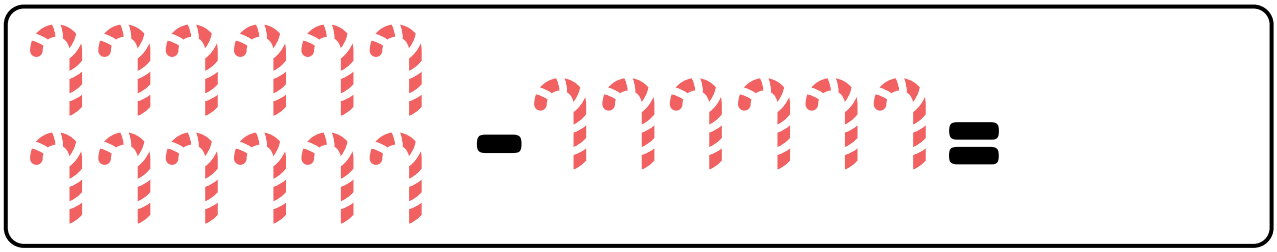

KINDERGARTEN

CHRISTMAS MATHS

Instructions: Find the answers to the following maths problems:

1 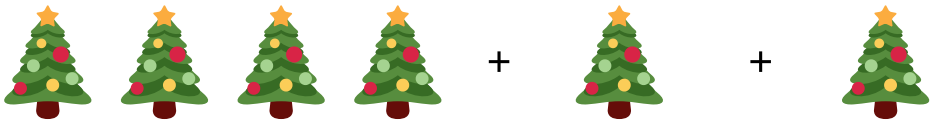 = ☐

2 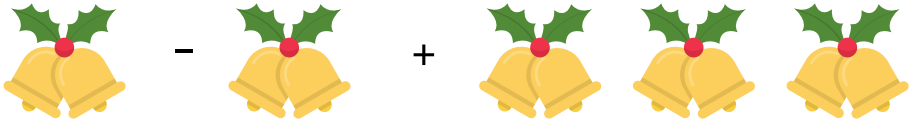 = ☐

3 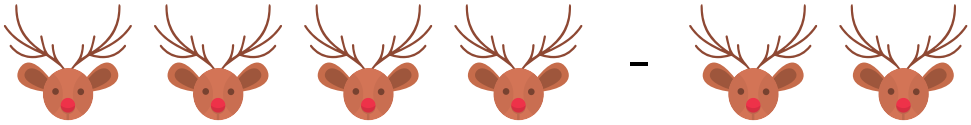 = ☐

4 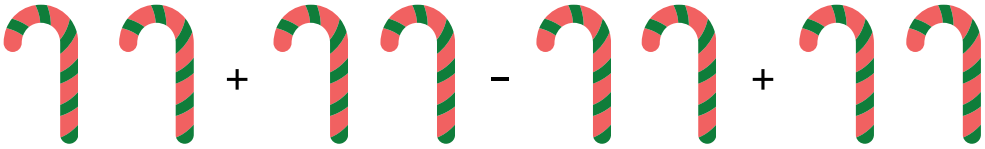 = ☐

5 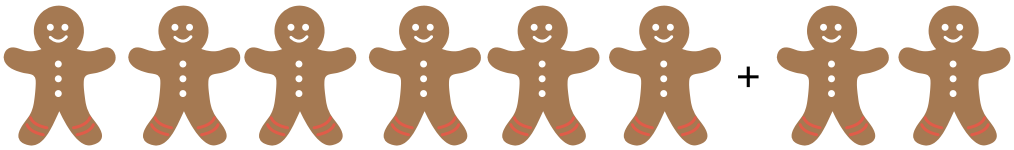 = ☐

6 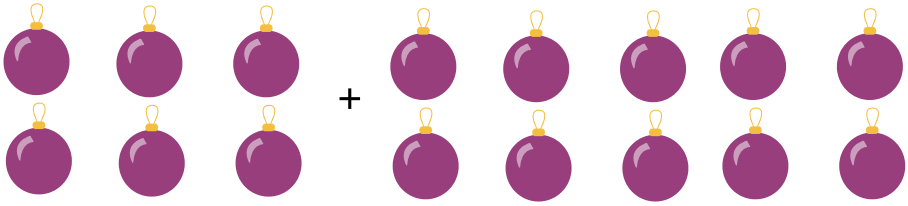 = ☐

7 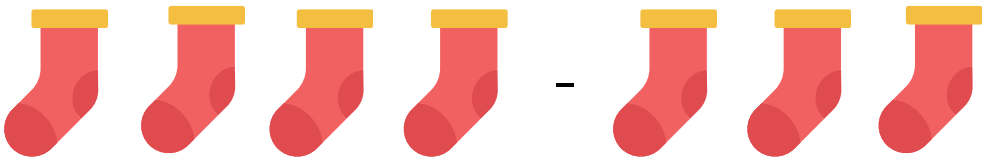 = ☐

8 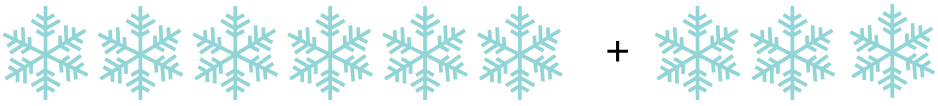 = ☐

Christmas Counting

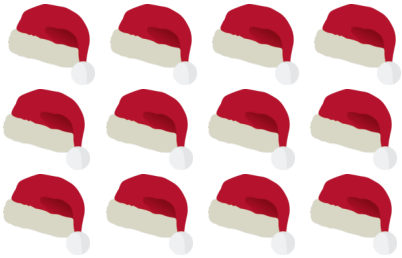

Directions: Count each set of objects and write the correct number.

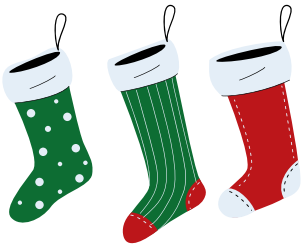

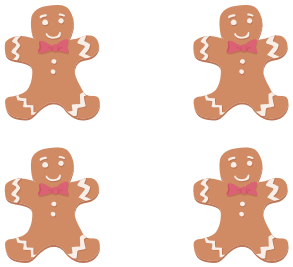

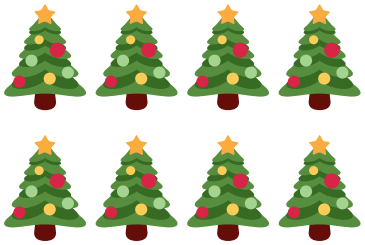

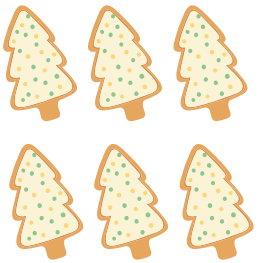

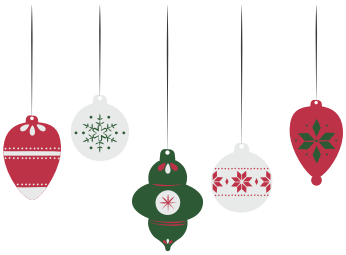

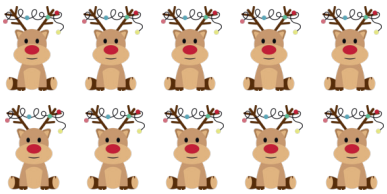

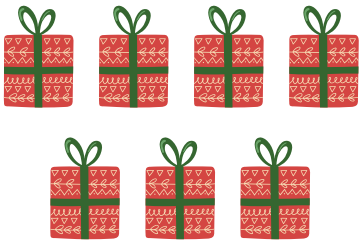

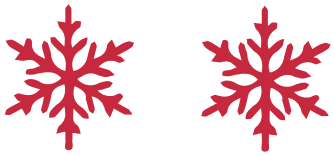

Xmas Math

Color & Count to ten with these fun Christmas counting exercises.

3+ 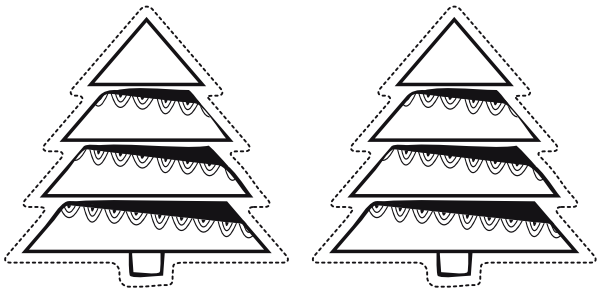

1+ 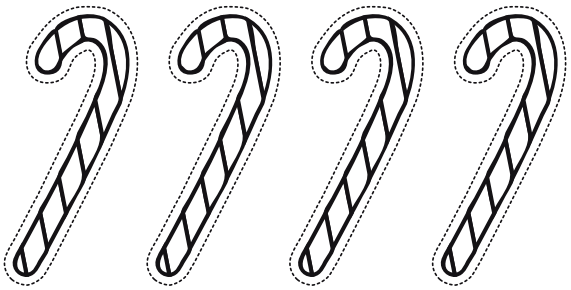

2+ 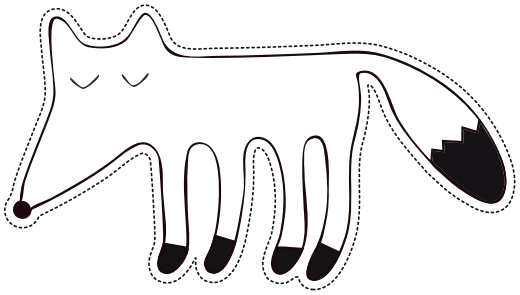

4+ 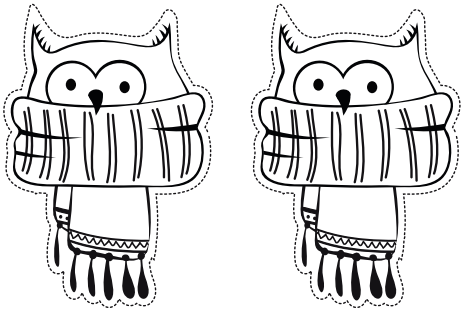

Xmas Math

Color & Count to ten with these fun Christmas counting exercises.

4+

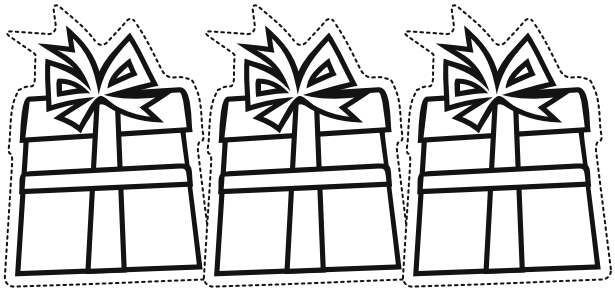

5+

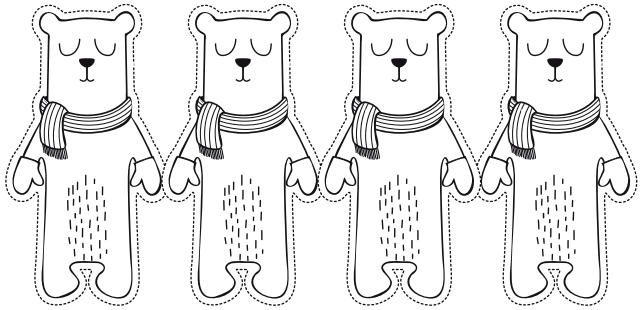

3+

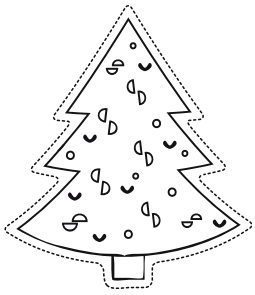

6+

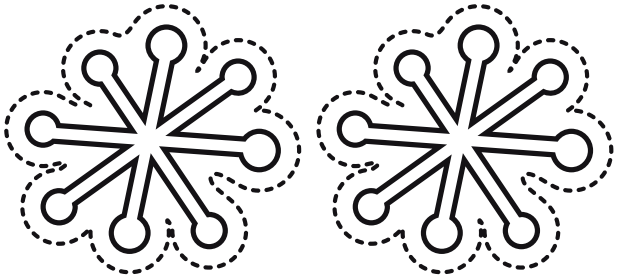

Xmas Math

Color & Count to ten with these fun Christmas counting exercises.

4+ 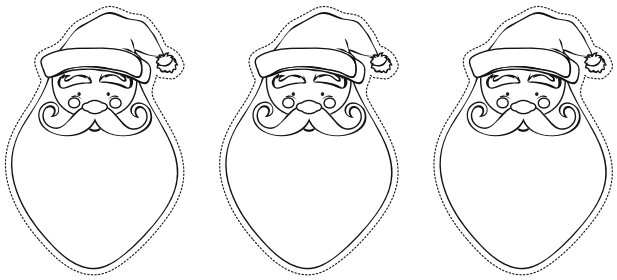

3+ 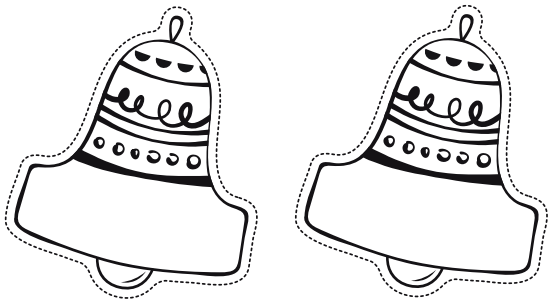

1+ 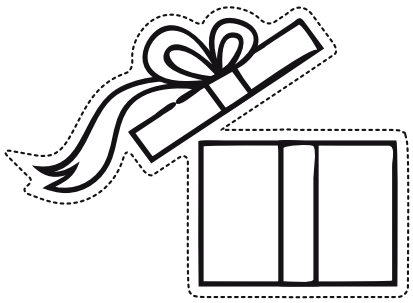

8+ 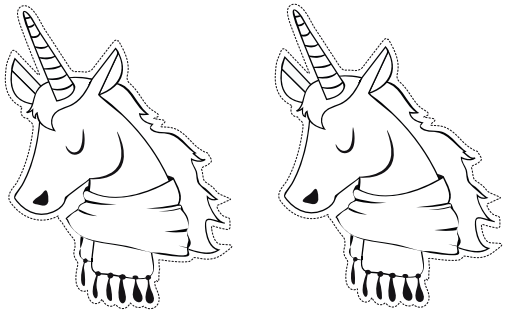

Christmas Math

Count the Christmas items and add numbers.Write the numbers in the box .

6 + 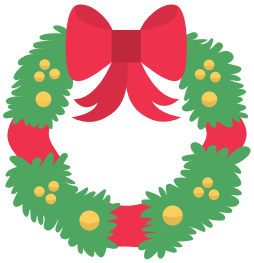	
8 + 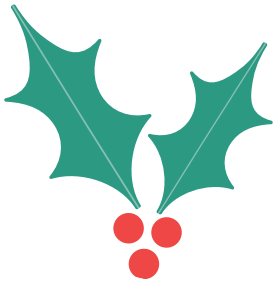	
2 + 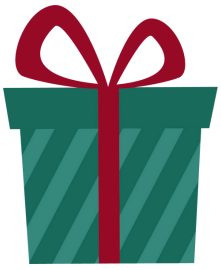	
3 + 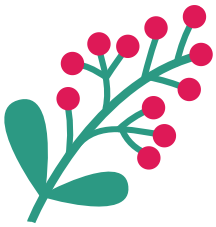	

Christmas Math

Count the Christmas items and add numbers.Write the numbers in the box .

2+ 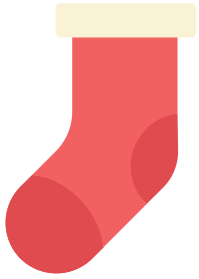

8+ 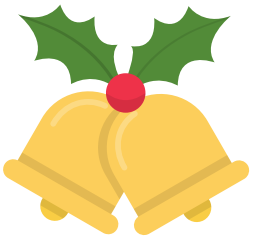

7+ 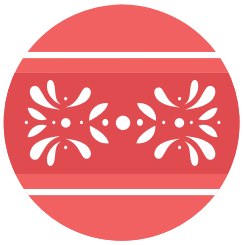

2+ 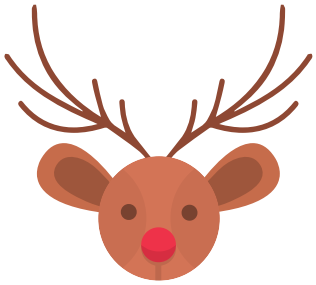

Christmas Math

Count the Christmas items and add numbers.Write the numbers in the box .

1 + 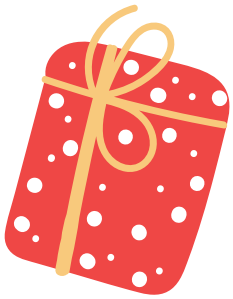

8+ 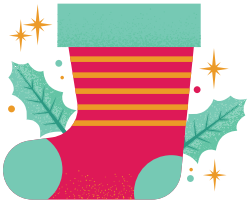

4+ 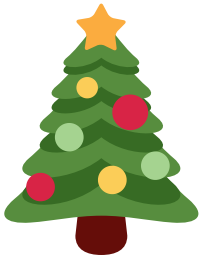

7+ 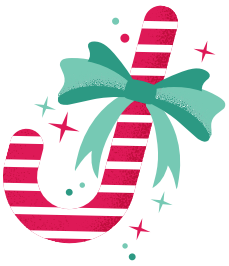

Count and Write Christmas

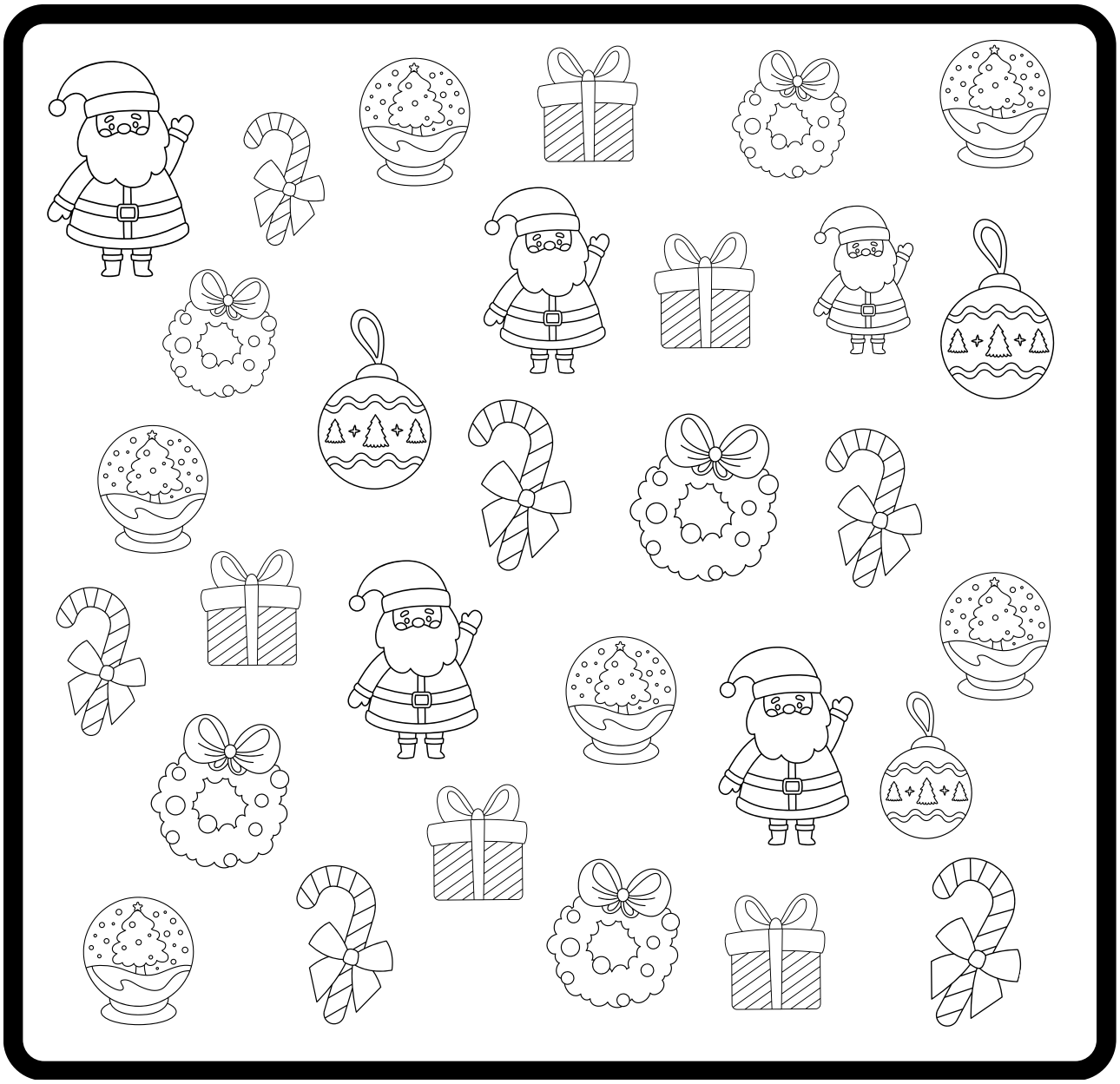

How many objects are there? Count, color and write.

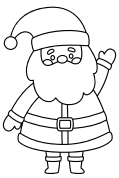 _____

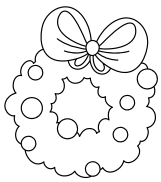 _____

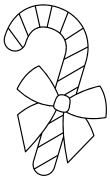 _____

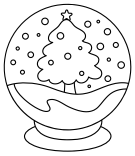 _____

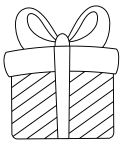 _____

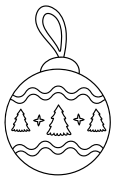 _____